Line and Shape Prompt Cards

1 Identify

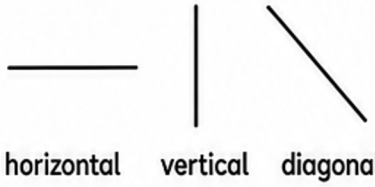

Name the lines you see.

2 Draw

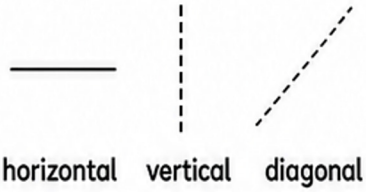

Draw one example of each line.

3 Count

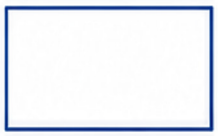

How many straight lines does the shape have?

4 Name It

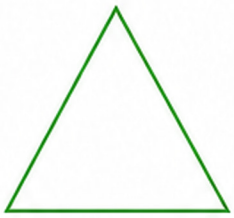

Name the shape.

5 Sort

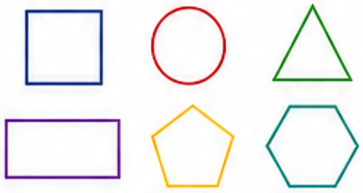

Sort the shapes into groups of your choice.

6 Describe

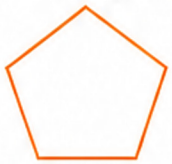

Describe the shape using sides, vertices and angles.

7 Create

Create a shape using only straight lines.

8 Transform

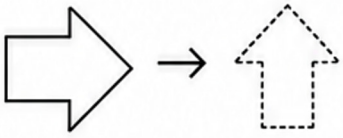

Rotate the shape a quarter turn.

9 Symmetry

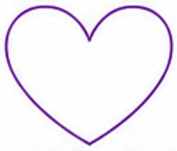

Does the shape have line symmetry? Draw the line(s).

10 Build

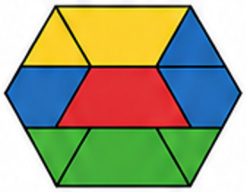

Build this shape using pattern blocks.

11 Real World

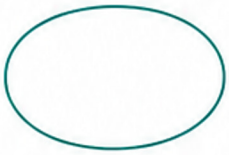

Find an object in the classroom that has this shape.

12 Challenge

Draw a shape with:

- 4 sides
- 2 pairs of parallel sides
- No right angles