Analogue Clock Faces

Name: _____ Date: _____

CLOCK VOCABULARY

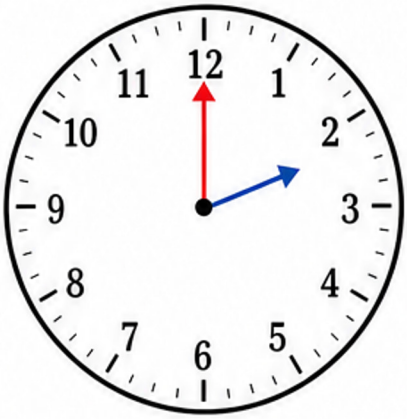

Minute hand
The long hand.
Counts the minutes.

Hour hand
The short hand.
Counts the hours.

● **Centre**
The point in the middle.

PARTS OF A CLOCK

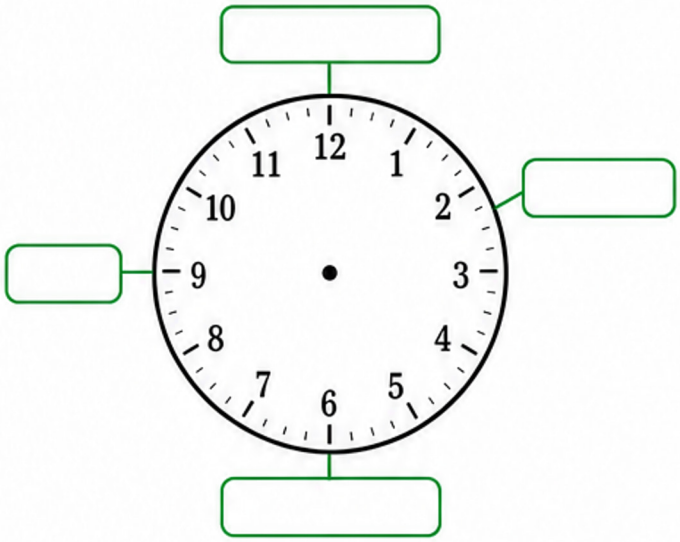

Label the parts on the clock.

USE THE CLOCK FACES

Draw the hands to show the times.

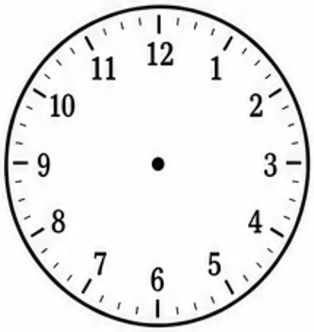

Time: _____

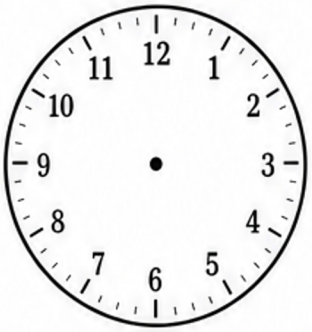

Time: _____

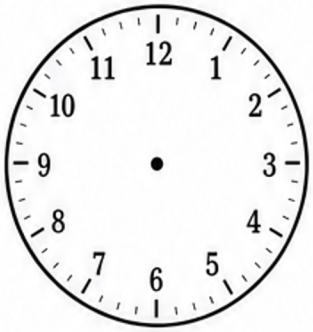

Time: _____

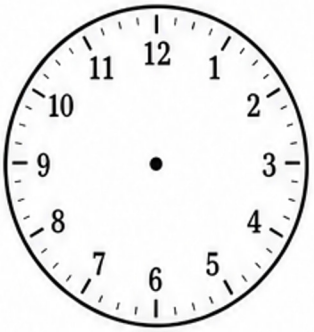

Time: _____

NOTES / EXAMPLES

YOUR TURN

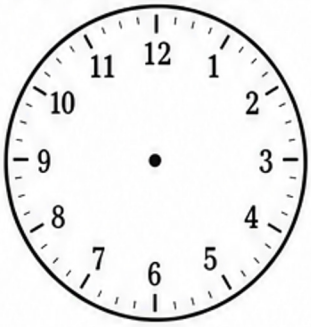

Draw a time on the clock and write it.

Time:

_____